Name: _____ Block: _____ Date:_____

Review – Seasons, Phases and Eclipse

1. Which of the following shows **winter** in the Northern Hemisphere?

a.

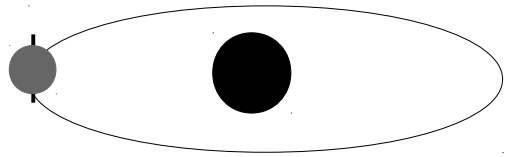

b.

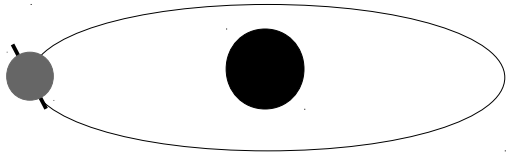

c.

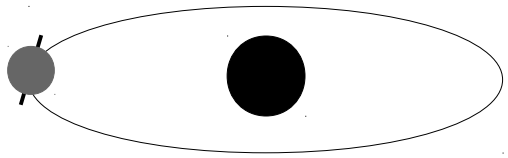

d.

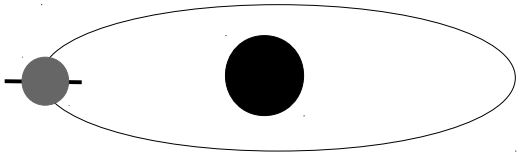

2. Which of the following shows **summer** in the Northern Hemisphere?

a.

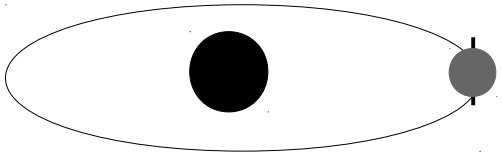

b.

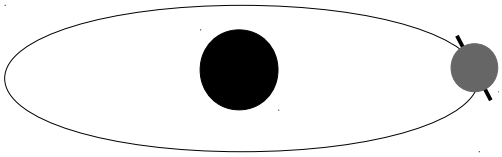

c.

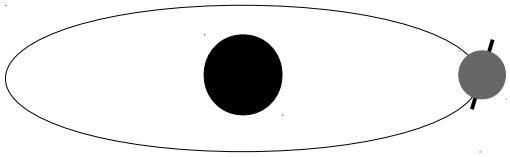

d.

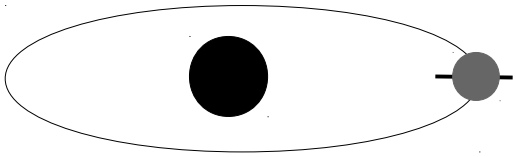

3.

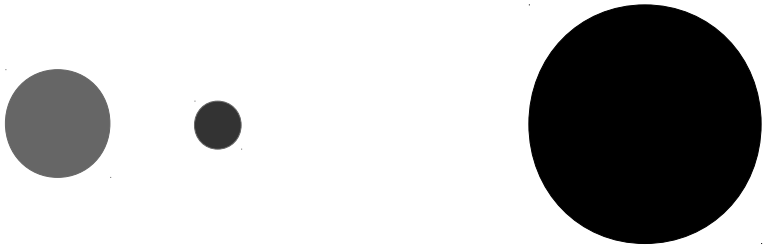

Which **phase of the moon** is visible from Earth in this diagram:

4.

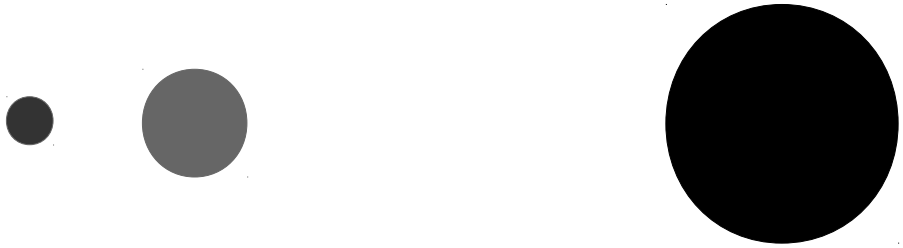

Which **phase of the moon** is visible from Earth in this diagram:

5.

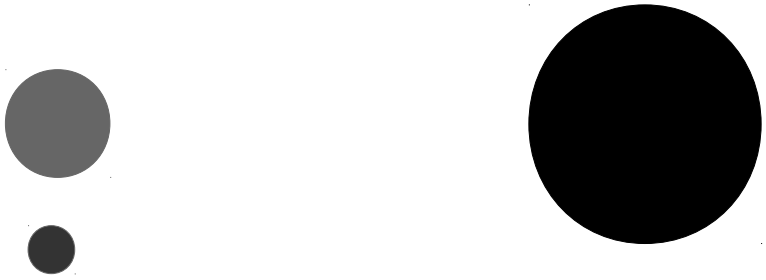

Which **phase of the moon** is visible from Earth in this diagram:

6.

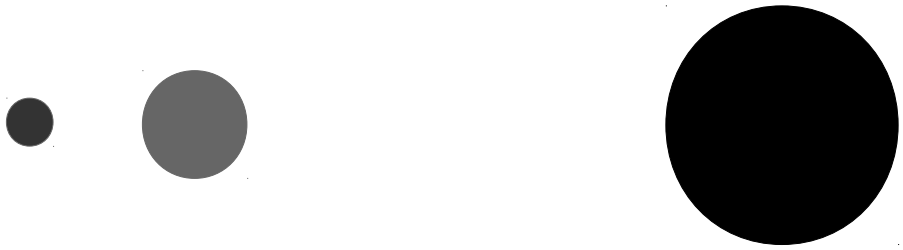

In this diagram, if everything is lined up exactly, what type of **eclipse** is visible from Earth?

7.

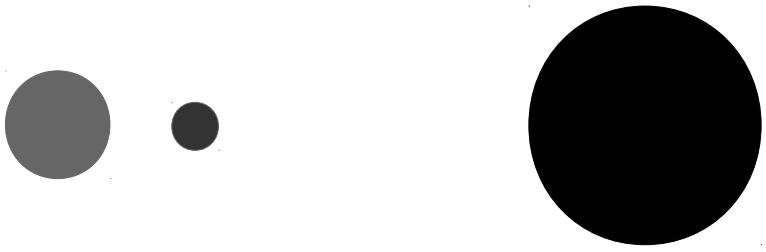

In this diagram, if everything is lined up exactly, what type of **eclipse** is visible from Earth?